Time: 10 Minutes	Paper Math 6 (T-1)	Total Marks: 10

5th Month, 1st Week, 5th Day	Exercise 9.3 Q # 1

☆ **Answer the following questions:** درج ذیل سوالات کے جواب دیں۔

Q.1. Use the concept of reflective symmetry to complete the given figures.

(2.5x4=10)

دی گئی اشکال کو عکسی تشاکل کا تصور رکھتے ہوئے مکمل کریں۔

(i)

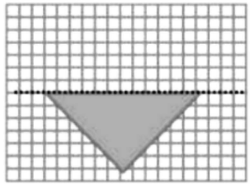

(ii)

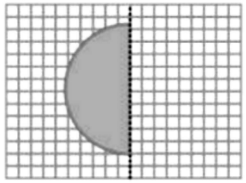

(iii)

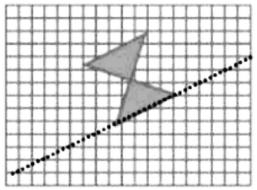

(iv)

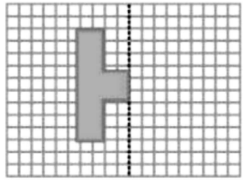

1

Time: 10 Minutes	Paper Math 6 (T-1)	Total Marks: 10

5th Month, 1st Week, 5th Day	Exercise 9.3 Q # 1

☆ **Answer the following questions:** درج ذیل سوالات کے جواب دیں۔

Q.1. Use the concept of reflective symmetry to complete the given figures.

(2.5x4=10)

دی گئی اشکال کو عکسی تشاکل کا تصور رکھتے ہوئے مکمل کریں۔

(i)

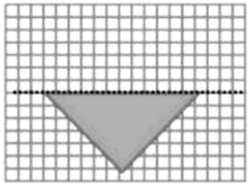

(ii)

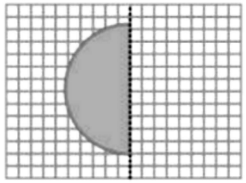

(iii)

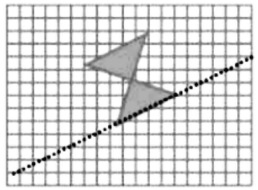

(iv)

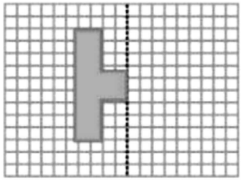

Time: 10 Minutes	Paper Math 6 (T-1)	Total Marks: 10

5th Month, 1st Week, 5th Day	Exercise 9.3 Q # 1

☆ **Answer the following questions:** درج ذیل سوالات کے جواب دیں۔

Q.1. Use the concept of reflective symmetry to complete the given figures.

(2.5x4=10)

دی گئی اشکال کو عکسی تشاکل کا تصور رکھتے ہوئے مکمل کریں۔

(i)

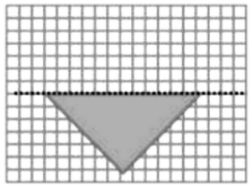

(ii)

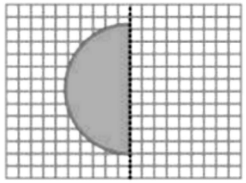

(iii)

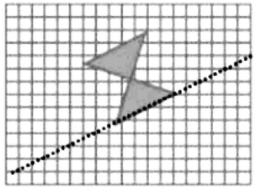

(iv)

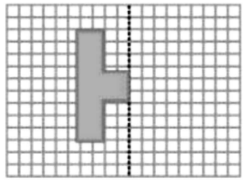

Time: 10 Minutes	Paper Math 6 (T-1)	Total Marks: 10

5th Month, 1st Week, 5th Day	Exercise 9.3 Q # 1

☆ **Answer the following questions:** درج ذیل سوالات کے جواب دیں۔

Q.1. Use the concept of reflective symmetry to complete the given figures.

(2.5x4=10)

دی گئی اشکال کو عکسی تشاکل کا تصور رکھتے ہوئے مکمل کریں۔

(i)

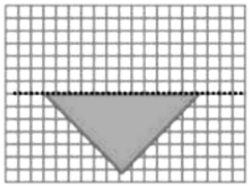

(ii)

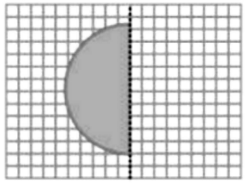

(iii)

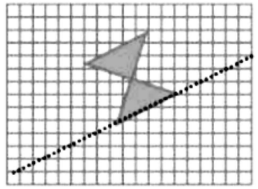

(iv)

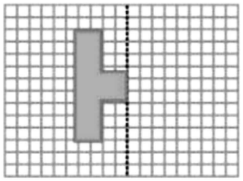